NAME _____ DATE _____

WORD PROBLEMS

Count the tens and ones and complete the statement.

1)

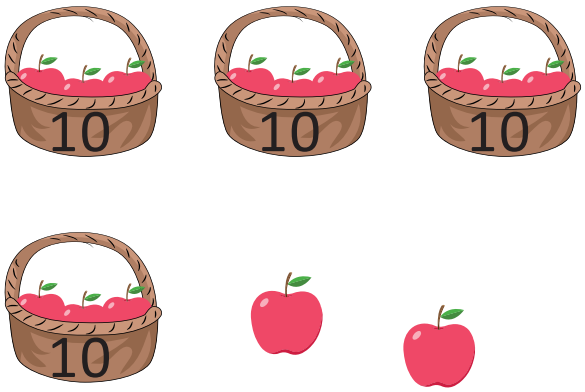

Tens	Ones

There are ____ apples.

2)

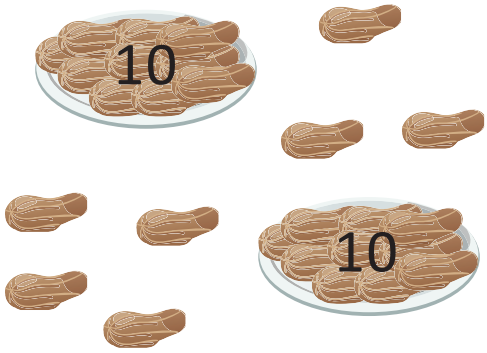

Tens	Ones

There are ____ peanuts.

3)

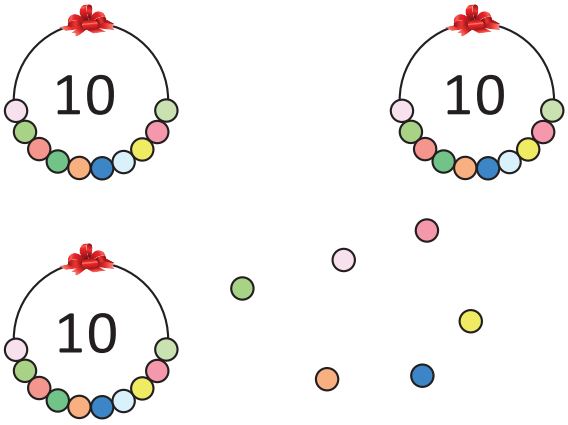

Tens	Ones

There are ____ beads.

4)

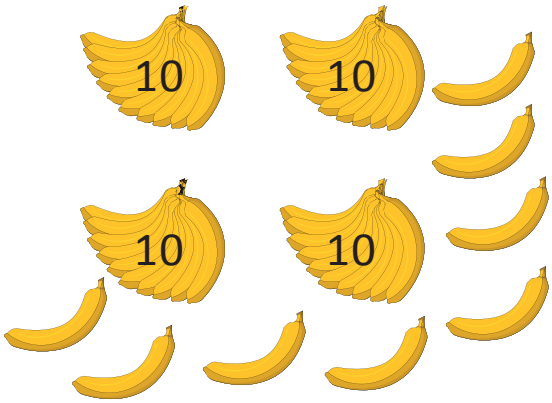

Tens	Ones

There are ____ bananas.

edubuzzkids.com © 2013. All Rights Reserved.